Name _____

Problem Solving: Use a Graph

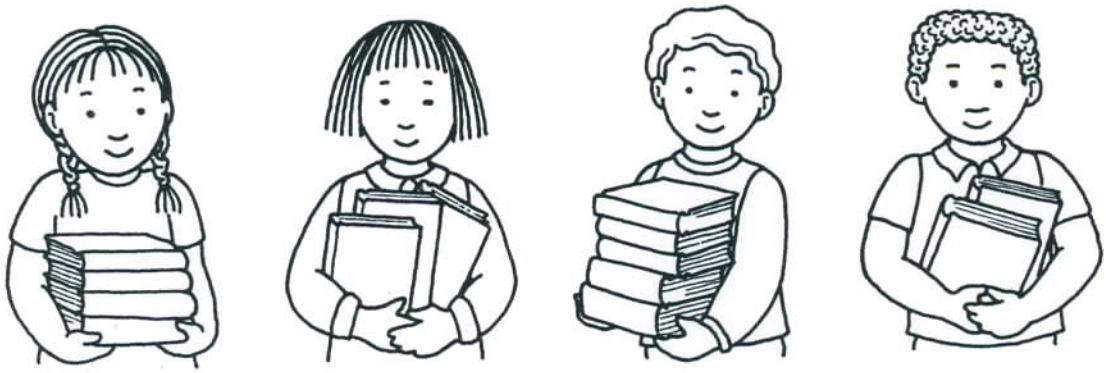

Who read the most books?

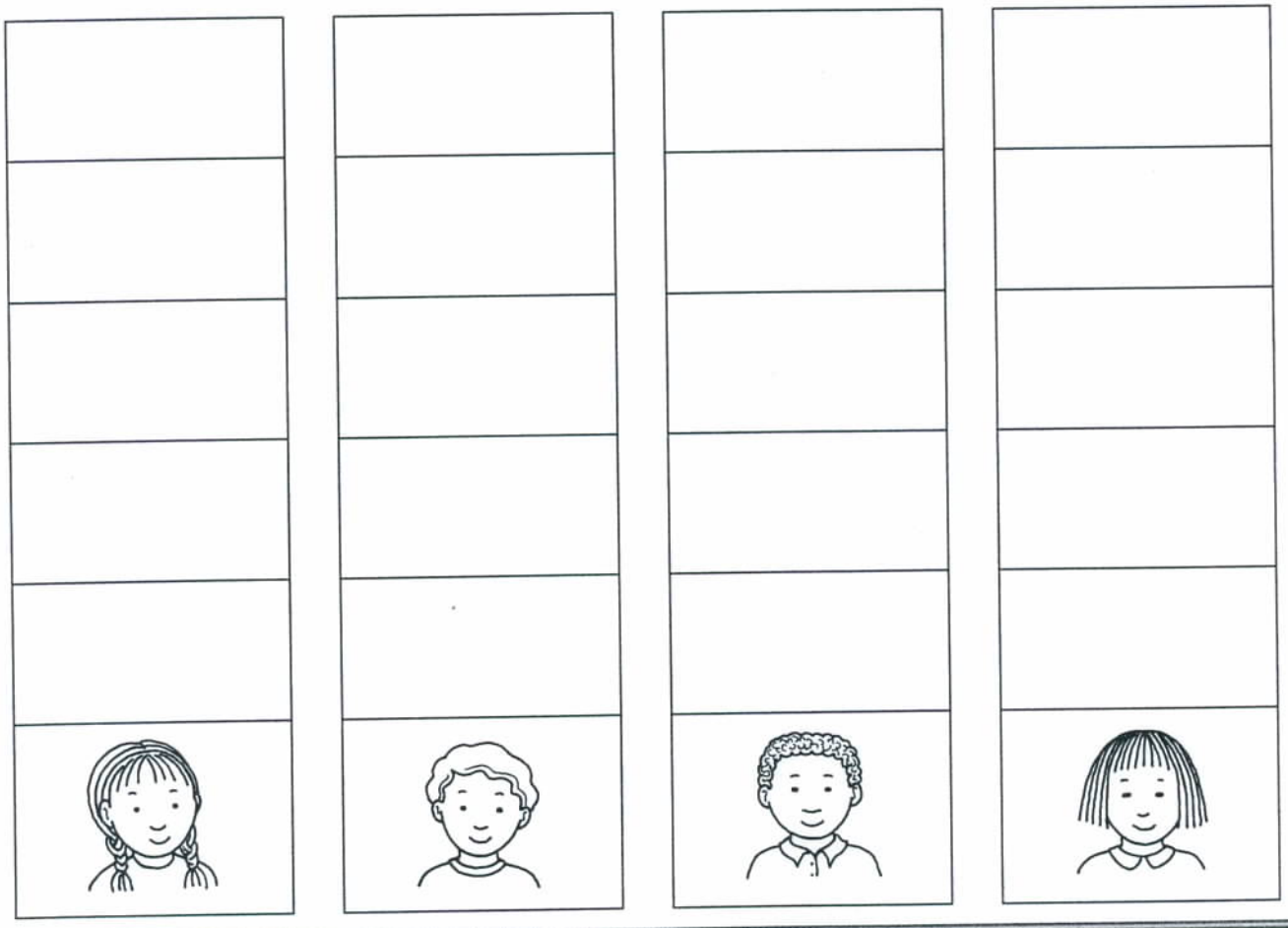

Directions: Have children count each child's books. Then have them color the boxes in the graph to show how many books each child read and tell who read the most books.

Copyright © Houghton Mifflin Company. All rights reserved.

Name _____

Picture Graphs

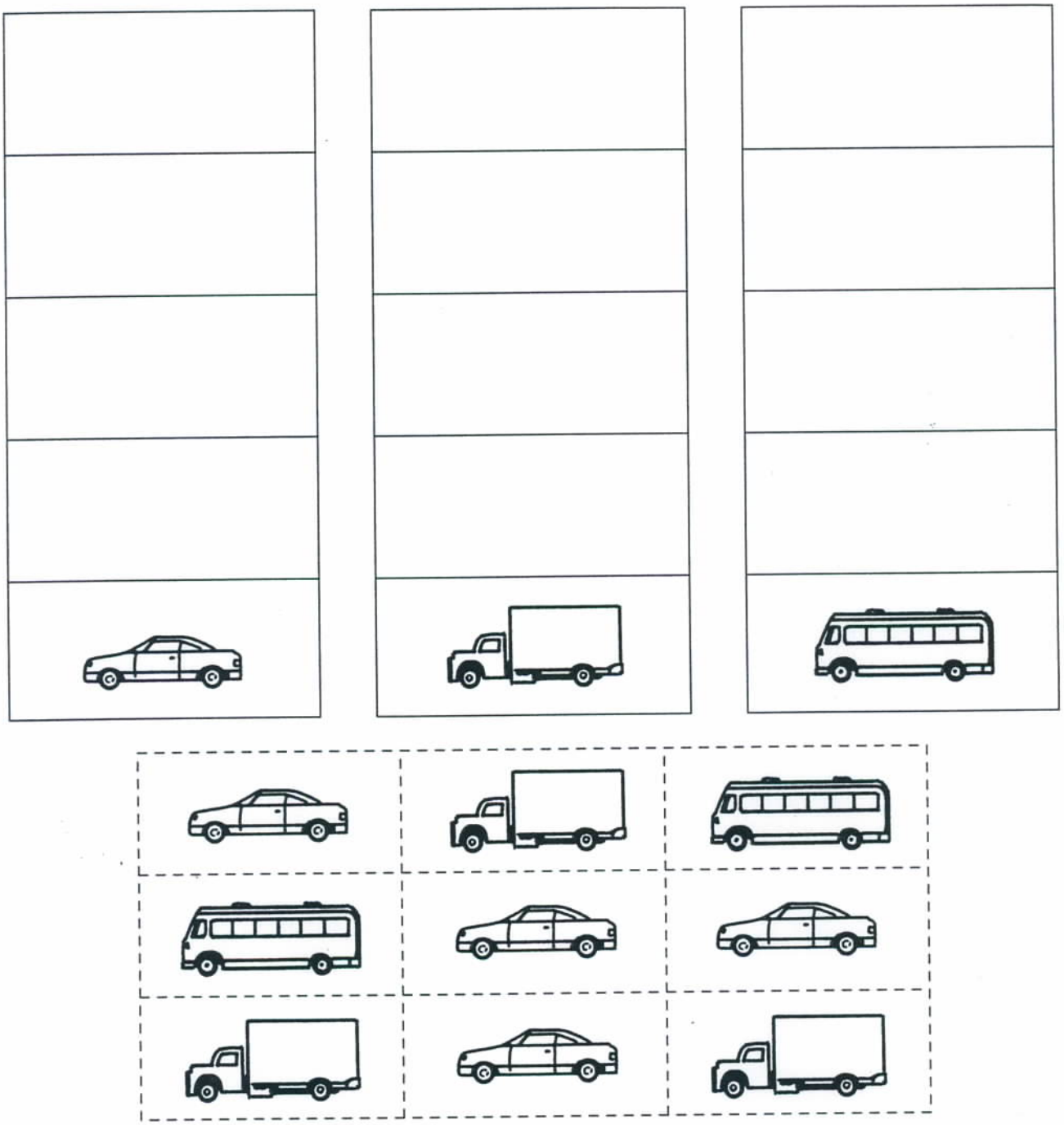

Directions: Have children cut out the boxes and paste each box in the correct column. Have them tell how many cars, trucks, and buses they pasted.

Copyright © Houghton Mifflin Company. All rights reserved.